	SDOOWL
	SUMMATIVE ASSESSMENT – II (2015-2016)
	ENGLISH COMMUNICATIVE
	Class - IX
	Time: 3 hours Maximum Marks: 70
	Instructions:
	The question paper is divided into three sections. Section A : Reading & OTBA 20 marks
	Section B : Writing and Grammar 25 marks
	Section C : Literature 25 marks
	SECTION A (READING & OTBA: 20 Marks)
1a	Read the following passage.
	Most scientists feel that a world population of between one and two billion can live on the Earth
	in a sustainable manner and with a reasonable standard of living (Southwick 161). As it stands,
	the world's population is at least three times that of the recommended level. Combined with
	what is a reasonable standard of living, that is to say that everyone would have an acceptable job, sufficient housing, a varied diet without fear of food and water shortages, adequate health
	care, education – all of the typical middle-class family values. Obviously, most people do not
	enjoy this standard of living (Southwick 161). If the six billion people presently populating the
	earth cannot attain such a standard of living, the population swells between eight and ten
	billion, how can they attain a middle class standard of living with the scare resources available
	? A flaw in Southwick's argument that Simon would probably argue is that with more people,
	comes more human capital. With more human capital, the likelihood that our innovation will
	discover a technological solution to the overpopulation problem increases. Other scientists compare population growth to the growth of a cancerous tumor. Both are characterized by
	rapid, uncontrolled growth, invasion and thus destruction of adjacent areas, spread to other,
	and loss of differentiation between individual components. Any two or more of these
	symptoms are indicative of cancer in the body; the human population currently displays all five
	symptoms (Southwick 161). Uncontrolled human population growth will not necessarily kill
	the earth, but civilization in its present form could collapse, as in the case of Easter Island.
	On the basis of your reading of the above passage, answer the following questions :
	<ul> <li>(1) Scientists believe that world population can survive with</li> <li>(2) A reasonable standard of living means availability of</li> </ul>
	<ul> <li>(3) Scientists compare population growth to a cancerous tumor as</li> </ul>
	(4) Easter Island came to an end due to
	(5) The word which means the same as 'PROBABLILITY' in the above passage
1b	Read the passage carefully and answer the questions that follow :
	He collapsed right in the middle of a packed courtroom. He was one of the country's
	most distinguished trial lawyers. He was also a man who was as well known for the three-
	thousand-dollar Italian suit that draped his well-fed frame as for his remarkable string of legal victories. I simply stood there, paralyzed by
	the shock of what I had just witnessed. The great Julian Mantle had been reduced to a victim
	and was now squirming on the ground like a helpless infant, shaking and shivering and
	sweating like a maniac.
	Everything seemed to move in slow motion from that point on. "My God, Julian's in trouble!"
	his paralegal screamed, emotionally offering us a blinding glimpse of the obvious. The judge
	looked panic-stricken and quickly muttered something into the private phone she had installed
	in the event of an emergency. As for me, I could only stand there, dazed and confused. Please
	don't die you old fool. It's too early for you to check out. You don't deserve to die like this. The bailiff, who earlier had looked as if he had been embalmed in his standing position, leapt into
	action and started to inform CPR on the fallen legal hero. The paralegal was at his side, for long
	blond curls dangling over Julian's ruby-red-face, offering him soft words of comfort, words that
	he obviously could not hear.
	The obviously could not rich.

	<ul> <li>(b) Why was his sweating like a maniac ?</li> <li>(c) What did the bailiff do suddenly ?</li> <li>(d) Who was at his side ?</li> <li>(e) Give the word from the passage which means 'somebody with specialist legal training'.</li> </ul>	
	(Open Text: 10 Marks) (* Please ensure that open text of the given theme is supplied with this question paper) Theme: Indigenous Games of India	
2a	"Viswanathan Anand became the Chess Champion of India at just fourteen, and entered the world chess elite at the beginning of the nineties." You are Sanjeeb Mukherjee from CNN-IBN. You watched an interview of Mr. Viswanathan Anand. Write an article based on his achievements in chess.	5
2b	How has the game of chess evolved from 'ashtapada' to its present day form ?	5
	SECTION B (WRITING & GRAMMAR: 25 Marks)	
3	Write a diary entry in 100 - 120 words as Suman the Captain of the Green Club in your school and your ideas of how to observe the Green Day at school.	5
4	<ul> <li>While returning from school, you watch a policeman chasing two criminals on a bike</li> <li>Make up an interesting short story about how the policeman finally showed exemplary courage and presence of mind and managed to nab the criminals. (150–200 words)</li> </ul>	10
5	Choose the most appropriate options from the ones given below to complete the following paragraph.         The Sahara (a) from the Red Sea, including parts of the Mediterranean coasts, to the outskirts of the Atlantic Ocean. To the south, it is (b) by the Sahel, a belt of semi-arid tropical savanna that (c) the northern region of central and western Sub-Saharan Africa.         (a) (i) stretches (ii) stretch         (iii) stretched (iv) stretching         (b) (i) delimit (ii) delimiting         (iii) delimited (iv) delimits         (c) (i) composes (ii) compose         (iii) composed (iv) is composing	3
6	In the following passage one word has been omitted in each line. Write the missing word along with the words before and after against the correct blank number. Before Missing Word After On the banks of the Ganga, where it emerges of the Himalayan foot hills, (a) (a) there are long stretches forest. There are (b) (b) villages the fringe of the forest inhabited (c) (c) by bamboo cutters and farmers. This area an (d) (c) ideal hunting ground.	4

7	Read the conversation given below and complete the paragraph that follows. Write the answers against the correct blank numbers in your answer sheet. Do not copy the whole	3
	sentences.	
	Mother: Rahul, where did you go around noon?	
	Rahul: I was with Sanjay at his house.	
	<b>Mother</b> : You should have told me about it. I was greatly worried.	
	Mother asked Rahul (a)around noon. Rahul replied that (b) with Sanjay at his house. Mother told him that (c) of that as she was greatly worried.	
	SECTION C (LITERATURE: 25 Marks)	
	Read one of the extracts given below and briefly answer the questions that follow:	
8	<ul> <li>"We are a proud family. Look at that mansion. It has fifty rooms. See the pillars and porches and balconies. The ceilings in the reception - rooms and the ball - room are twenty - eight feet high".</li> <li>(a) Describe the room.</li> <li>(b) What do the above lines tell us about the speaker ?</li> </ul>	3
	(c) What is meant by 'mansion'?	
	OR	
	Oh, I Wish I'd looked After Me Teeth.	3
	And spotted the perils beneath.	
	All the toffees I chewed	
	And the sweet sticky food,	
	Oh, I Wish I'd looked after me teeth.	
	(a) What does the title of the poem suggest about the feelings of the poet?	
	(b) Why does the speaker say that she has paved the way for cavities and decay?	
	(c) What is meant by 'sweet sticky food'?	
	Answer the following questions in 30 to 40 words each: $(2+2+2+2)$	
9a	Why did the convict hate the church ? (The Bishop's Candlesticks)	2
9b	Why did the poet laugh at her mother's false teeth?	2
9c	What did the narrator of 'The Man Who Knew Too Much' observe the 'Professor' doing in the cookhouse?	2
9d	Why does the convict sob when the Bishop asks him about his life?	2
	Answer one of the following questions in 80-100 words	
10	The poetess Pam Ayres stubbornly refused to pay attention to dental hygiene in her	4
	childhood. Do you agree or not? Comment.	
	OR	
	John's life story stands in stark contrast to his beliefs. Comment.	4
	Answer one of the following questions in 150-200 words	
11	Why does Gulliver conceal the secret of his clothes? Who helped him in this plan?	10
	The Houyhnhnms seem like model citizens, and Gulliver's intense grief when he is forced to	10
	leave them suggests that they have made a great impact on him. Give a reasoned answer	
	reflecting on the character traits of Houyhnhnms. OR	
		10
	Describe how George made the Irish stew. OR	10
		10
	What opinion does Jerome have about Cistercian monks?	10
	-000000-	
	NLCS/09/163 Roll No. 6MEB4L	U

NLCS/09/163	Roll No.	6MEB4LU
	SUMMATIVE ASSESSMENT – II(2015-2016)	
	MATHEMATICS Class – IX	
Time allowed : 3 hours	Maxim	num Marks : 90

	<ul> <li>(ii) The question paper consists of 31 questions divided into five sections A, B, C, D and E. Section-A comprises of 4 questions of 1 mark each, Section-B comprises of 6 questions of 2 marks each, Section-C comprises of 8 questions of 3 marks each and Section-D comprises of 10 questions of 4 marks each. Section E comprises of two questions of 3 marks each and 1 question of 4 marks from Open Text theme.</li> <li>(iii) There is no overall choice.</li> <li>(iv) Use of calculator is not permitted.</li> </ul>	
	Question numbers 1 to 4 carry one mark each.	
1	Construct a line segment of length 8 cm and draw its line of symmetry.	1
2	If the radius of the sphere is doubled, Find the ratio of volume of the new sphere to the original sphere.	1
3	Mean of 10 observation is 12. If each observation is increased by 3, find the new mean.	1
4	The ages (in years) of 12 persons are given below : 42, 48, 48, 50, 56, 43, 47, 56, 60, 65, 56, 65 Find the mode.	1
	SECTION-B	
_	Question numbers 5 to 10 carry two marks each.	
5	In $\Delta XYZ$ , A and B are points on sides XZ and YZ respectively. YA and YB intersect at O. If AB  XY, than show that = ar ( $\Delta AOX$ ) = ( $\Delta BOY$ )	2
6	Construct an angle of 135° at the initial point of a given ray, using compass and ruler.	2
7	In the figure, ABCD is a square. Find the measure of $\angle CDB$ .	2
8	$A_{A} = B_{B}$ The total surface area of a solid right circular cylinder is 231 cm <sup>2</sup> . Its curved surface	2
8	area is two thirds of the total surface area. Find the radius and height of the cylinder.	2
8 9	area is two thirds of the total surface area. Find the radius and height of the cylinder. The marks obtained out of 100 by the students of a class are given in the following	2
	area is two thirds of the total surface area. Find the radius and height of the cylinder. The marks obtained out of 100 by the students of a class are given in the following table :	
	area is two thirds of the total surface area. Find the radius and height of the cylinder. The marks obtained out of 100 by the students of a class are given in the following	
	area is two thirds of the total surface area. Find the radius and height of the cylinder.The marks obtained out of 100 by the students of a class are given in the following table :Marks30-4040-5050-6060-7070-8080-90Number of students22283240208	
	area is two thirds of the total surface area. Find the radius and height of the cylinder.The marks obtained out of 100 by the students of a class are given in the following table :Marks30-4040-5050-6060-7070-8080-90Number of students22283240208If a student is selected at random, find the probability that he/she is a student who	
9	area is two thirds of the total surface area. Find the radius and height of the cylinder.The marks obtained out of 100 by the students of a class are given in the following table :Marks30-4040-5050-6060-7070-8080-90Number of students22283240208If a student is selected at random, find the probability that he/she is a student who scored 50 or more but less than 70.	2
	area is two thirds of the total surface area. Find the radius and height of the cylinder.The marks obtained out of 100 by the students of a class are given in the following table :Marks30-4040-5050-6060-7070-8080-90Number of students22283240208If a student is selected at random, find the probability that he/she is a student who scored 50 or more but less than 70.The blood group of students of Class X are recorded as below :	
9	area is two thirds of the total surface area. Find the radius and height of the cylinder.The marks obtained out of 100 by the students of a class are given in the following table :Marks30-4040-5050-6060-7070-8080-90Number of students22283240208If a student is selected at random, find the probability that he/she is a student who scored 50 or more but less than 70.The blood group of students of Class X are recorded as below :Blood groupABABO	2
9	area is two thirds of the total surface area. Find the radius and height of the cylinder.The marks obtained out of 100 by the students of a class are given in the following table :Marks30-4040-5050-6060-7070-8080-90Number of students22283240208If a student is selected at random, find the probability that he/she is a student who scored 50 or more but less than 70.The blood group of students of Class X are recorded as below :Blood group ABABONumber of Students2238253535	2
9	area is two thirds of the total surface area. Find the radius and height of the cylinder.The marks obtained out of 100 by the students of a class are given in the following table :Marks30-4040-5050-6060-7070-8080-90Number of students22283240208If a student is selected at random, find the probability that he/she is a student who scored 50 or more but less than 70.The blood group of students of Class X are recorded as below :Blood groupABABO	2
9	area is two thirds of the total surface area. Find the radius and height of the cylinder.The marks obtained out of 100 by the students of a class are given in the following table :Marks30-4040-5050-6060-7070-8080-90Number of students22283240208If a student is selected at random, find the probability that he/she is a student who scored 50 or more but less than 70.The blood group of students of Class X are recorded as below :Blood groupABABONumber of Students22382535If a student is chosen at random, find the probability that he/she has A blood group.	2

12	Draw a histogram for the given data :	3			
	Class Frequenc				
	Interval y				
	20 - 25     21       25 - 30     22				
	30 - 35 50				
	35 - 40 75				
	40 - 45 67				
	45 - 50 51				
	50 - 55 18				
13	In $\triangle$ PQR ; X, Y and Z are respectively the mid-points of sides PQ, P	3			
	QR and PR. If ar ( $\Delta$ XPZ) = 12 cm <sup>2</sup> , find ar ( $\Delta$ ZYR).				
	Q Y R				
14	In the given figure, a straight line I passing through the	3			
	centre O of the circle bisects the chords AB and CD. Prove that AB $\parallel$ CD.				
15	Draw an obtuse angle and divide it into four equal parts. Measure each equal part. Write steps of construction.	3			
16	ABCD is a parallelogram whose diagonals AC and BD are equal to each other. Prove that ABCD is a rectangle.	3			
17	In a parallelogram PQRS shown in the figure below, the bisector of $\angle Q$ also bisects side SR at X. Prove that $PQ=2PS$ .	3			
18	The population of a village is 4000. It requires 100 litres of water per head per day. There is a water tank in the village whose length, breadth and height are 10 m, 20 m and 800 cm respectively. Find the number of days for which the water of this tank will last.	3			
	SECTION-D				
	Question numbers 19 to 28 carry four marks each.				
19	Draw a histogram and frequency polygon for the marks of students given below :	4			
	Marks         0 - 10         10 - 30         30 - 45         45 - 50         50 - 60				
	Number of Students8321896				
20	PQRS is a quadrilateral. A, B, C and D are mid-points of sides PQ, QR, RS and SP respectively and are joined to form a parallelogram. Show that area of parallelogram ABCD is half the area of quadrilateral PQRS.				
21	Prove that an isosceles trapezium is always cyclic and its diagonals are equal. 4				
22	Construct $\Delta RTS$ given $\angle R = 45^\circ$ , RS = 4.5 cm and RT + TS = 6.3 cm.	4			
23	ABCD is a parallelogram in which P and Q are mid – points of AB and DC respectively. 4				

		$\Delta \cap$ and $DP$	intersect a	t noint X	and BO ar	nd PC interse	ect at noint V	Prove that	· •	
		(i) APC	Q is a paral Y is a paral	llelogram	l.		is a parallel			
2	4					o celebrate hi	s birthday wi	th the small (	children of his	4
						is 44352 cm <sup>2</sup> epicted by De		e of methane	e gas will be	
2	5					ollow hemis				4
		12 cm and 1 cm.	0 cm respe	ctively. F	Find the co	ost of paintin	g it all over	at the rate o	f`2 per sq.	
2	:6		•			ds are 108 cr dimensions c		and 96 cm <sup>2</sup>	respectively.	4
2	7			0		•	0		he rate of `4	4
		•			0	ts inner curv				
2	8							nthly fees, s	o that he can	4
				1		d. Data is a		4500 4750	4750 0000	
		Monthly School	250-500	500- 750	750- 1000	1000-1250	1250-1500	1500-1750	1750-2000	
		Fee (in `)		750	1000					
		No. of	14	16	18	12	14	8	8	
		Schools						C C	C C	
			l is selecte	ed at ra	ndom, fir	nd the prob	ability that	t the schoo	ol is having	
		(i) mini	mum fee.	(i	i) maximu	im fee.	(iii)	fee less th	nan` 1000.	
		(iv) fee `	1000 or mo	ore but les						
		<i></i>	_		SECTION-I					
		(* Please				ven theme is s			on paper.)	
2	9	Form a line				umption and			for a month,	3
2	. /					as per Delhi				5
3	0								each of the	3
		following a						5		
		(1) Geys	er	(2)	Tube lig	jht (3)	Ceiling Fan			
3	1				5	ectricity bill iven on page			s ` 7540 for a	4
									FSTNLNI	B
			SL		IVE AS	SESSMEN	T – II (201	5-16)		
						CE Class –	•			
		Time allo	wed: 3 hou	rs				aximum Mar	ks: 90	
		General	Instruction	s :						
	<ul> <li>(i) The question paper comprises of three Sections, A, B and C. You are to attempt all the sections.</li> <li>(ii) All questions are compulsory.</li> </ul>									
		<ul> <li>(iii) All questions of Section-A, Section-B and Section-C are to be attempted separately.</li> <li>(iv) Question numbers 1 to 3 in Section-A are one mark questions. These are to be</li> </ul>								
			iestion num swered in <b>o</b> i				INK QUESTIONS	. These are t	u be	
						<b>n-A</b> are <b>two</b> i	marks questio	ons. These ar	re to be	
			swered in at				1			
						n-A are three	<b>marks</b> questi	ons. These a	re to be	
			swered in al			ν Λ οπο <del>Γ</del>		ono Thiri	ro to be	
			iestion num swered in at			on-A are five	marks questi	uns. These a	re to de	
		dfi			nus each.					

	<ul> <li>(viii) Section B has 3 OTBA questions. Question number 22 is two marks, Question number 23 is three marks and Question number 24 is five marks question.</li> <li>(ix) Question numbers 25 to 33 in Section-C are multiple choice questions based on practical skills. Each question is a one mark question. You are to select one most appropriate response out of the four provided to you.</li> <li>(x) Question numbers 34 to 36 in section C are two marks questions based on practical skills. These are to be answered in about 30 words each.</li> </ul>	
	SECTION-A	
1	Write the names of the elements present in quicklime.	1
2	Write the charge and mass of an electron.	1
3	What is the cell wall of fungi made up of?	1
4	A water tank 2m deep, 2m broad and 4m long is fully filled with water. Calculate the total thrust on the bottom of the tank. The density of water = $10 \text{kg/m}^{-3}$ .	2
5	Explain in brief the working of the megaphone.	2
6	<ul> <li>Calculate the number of particles in each of the following :</li> <li>(i) 0.5 mole of Carbon atoms</li> <li>(ii) 7g Nitrogen molecules</li> <li>(iii) 17.75 g of hydrochloric acid</li> </ul>	3
7	Differentiate between an isotope and an isobar. Give an example in each category.	3
8	<ul> <li>(a) Both helium and beryllium have two electrons in the valence shells. Helium is a noble gas where as Beryllium is a metal, justify.</li> <li>(b) Hydrogen exists in three isotopic forms. Why are the isotopes of hydrogen chemically alike?</li> </ul>	3
9	<ul> <li>An organism 'A' has a notochord, a dorsal nerve cord and is triploblastic, coelomate.</li> <li>(i) State the phylum of animal 'A'.</li> <li>(ii) State the class of 'A', if it is warm blooded and gives birth to young ones.</li> <li>(iii) How many chambers are there in its heart ?</li> </ul>	3
10	Differentiate between 'Healthy and Disease Free' in terms of (i) nature of body functioning (ii) level of considerations.	3
11	Explain three conditions on which the severity of disease manifestation depends.	3

12	A block of wood of mass 6 kg and dimensions 50 cm $\times$ 20 cm $\times$ 20 cm is placed on a table top	2
ΙZ	<ul> <li>A block of wood of mass 6 kg and dimensions 50 cm × 30 cm × 20 cm is placed on a table top.</li> <li>Find the pressure exerted if the block lies on the table top with sides of dimension :</li> <li>(a) 50 cm × 30 cm</li> <li>(b) 30 cm × 10 cm</li> </ul>	ა
13	Explain what is ultrasonography. Give its two applications.	3
14	Calculate the kinetic energy of a car of mass 500 kg moving with a velocity of 36 km/h. Find the kinetic energy if the velocity of the car becomes half.	3
15	<ul> <li>(a) Define Power. Write its SI unit.</li> <li>(b) Compute the power required by a man to move a 10 kg mass so as to change the speed of mass from 10 m/s to 20 m/s in 5 sec.</li> </ul>	3
16	<ul> <li>Ravi is a poor labourer. For last few days he used to feel pain, in his lower abdomen as well as in his back. When he went to a doctor, the doctor prescribed some clinical tests as well as ultrasonography of lower abdomen. When Rita, who lived nearby came to know of this, she decided to give financial help to Ravi.</li> <li>After tests and ultrasound it was found that there was a stone in the left kidney of Ravi. Rita asked her neighbours to contribute for the operation. All the neighbours contributed for the operation as well as subsequent medical expenses. Now Ravi is absolutely fit.</li> <li>(a) What is ultrasonography? Explain its working principle.</li> <li>(b) What values are shown by Rita and her neighbours?</li> </ul>	3
17	<ul> <li>(a) Write the chemical formulae of the following : <ul> <li>(i) Calcium Oxide</li> <li>(ii) Magnesium Chloride</li> <li>(iii) Aluminium hydroxide</li> </ul> </li> <li>(b) Calculate the number of molecules of sulphur (S<sub>8</sub>) present in 128g of solid sulphur. (Atomic mass S=32u)</li> </ul>	5
18	Study the figure and answer the following questions : A A B (a) Label A and B (b) Identify the organism and its kingdom. (c) Name two organisms (other than the one shown here) belonging to the same kingdom.	5
19	Discuss in detail the causative organism, symptoms, transmission and prevention and control of Dengue.	5
20	<ul> <li>(a) Define relative density of a substance.</li> <li>(b) The relative density of a aluminium is 2.7. What is its density in S.I. system ?</li> <li>(c) The volume of a 50 g of a substance is 20 cm<sup>3</sup>. If the density of water is 1g/cm<sup>3</sup>, will the substance float or sink ?</li> </ul>	5
21	<ul> <li>(a) Define the work done by a constant force. Write its SI unit and define this unit.</li> <li>(b) A 3000 kg truck moving at a speed of 72km/h stops after covering some distance. The force applied by brakes is 24000 N. Compute the distance covered and work done by this force.</li> </ul>	5
	SECTION – B (OTBA)	
	(* Please ensure that open text of the given theme is supplied with this question paper.)	
	Handling Drought in our Country	
22		2

	organizations which have taken up experiments to assess the efficacy of cloud seeding.	
24	What are the issues of current concern in drought prone areas?	5
	Section – C	
25	Reflection of sound obeys the law :	1
<i></i>	(a) $\angle i > \angle r$ (b) $\angle r > \angle i$ (c) $\angle i = \angle r$ (d) none of the abo	
26	<ul> <li>The objective of the experiment to compare the value of pressure exerted by a cuboid we kept on different faces on loose sand is :</li> <li>(a) to find relationship between the force and mass of the cuboid.</li> <li>(b) to find the relationship between force and total area of the cuboid</li> <li>(c) to find the relationship between force and surface area in contact.</li> <li>(d) to find the relationship between force and volume of the cuboid.</li> </ul>	when 1
27	A pulse was created in a slinky of length 4 m by a group of four students John, Kishore, F and Pinky. They observed that it returned after reflection at the point of creation 5 times i and calculated the speed of pulse through slinky is :	
	Student John Kishore Farah Pinky	
	Speed m/s 2 4 6 3	
	The correct result is calculated by :	
	(a) John (b) Kishore (c) Farah (d) Pinky	
28	Funeria differs from Dryopteris in having :(a)Seed bearing plants(b)Vascular bundle(c)A dependent sporophyte(d)A non- dependent sporophyte	1
29	<ul> <li>Sodium chloride reacts with silver nitrate to form silver chloride and sodium nitrate, then</li> <li>(a) mass of sodium chloride is equal to mass of sodium nitrate</li> <li>(b) mass of silver nitrate is equal to mass of silver chloride</li> <li>(c) total mass of sodium chloride and sodium nitrate is equal to the total mass of silver chloride.</li> <li>(d) total mass of sodium chloride and silver nitrate is equal to the total mass of silver chloride and sodium nitrate.</li> </ul>	silver
30	Sodium sulphate <sub>(aq)</sub> + Barium chloride <sub>(aq)</sub> $\rightarrow$ Barium sulphate <sub>(s)</sub> + Sodium chloride <sub>(aq)</sub> . In the above chemical reaction to verify the Law of Conservation of mass, the colou Barium sulphate obtained would be : (a) red (b) white (c) orange (d) yellow	1 ur of
31	Four students A, B, C and D observed the flowers and seeds of maize plant. They reported their observations as follows. Identify the correct option : (a) trimerous flowers and monocotyledonous seeds (b) trimerous flowers and dicotyledonous seeds (c) pentamerous flowers and monocotyledonous seeds (d) pentamerous flowers and dicotyledonous seeds	have 1

32	Identify the type of plant from figures A and B : 1			
	<ul> <li>(a) figure B is a dicotyledonous plant and figure A is a monocotyledonous plant.</li> <li>(b) figure A and B both are monocotyledonous plants.</li> <li>(c) figure A and B both are dicotyledonous plants.</li> <li>(d) figure B is a monocotyledonous plant and figure A is a dicotyledonous plant.</li> </ul>			
33	Malaria disease is caused due to : (a) salmonella (b) trypanosome (c) plasmodium (d) lieshmania	1		
34	If mass of a body is increased by two times, what will be the effect on its density and why?	2		
35	<ul> <li>When a body is fully immersed in a liquid, fill in the blanks on the basis of your observations.</li> <li>(a) The apparent loss in its weight will be in denser medium.</li> <li>(b) The apparent loss in above case (a) is due to thrust exerted by the liquid.</li> </ul>	2		
36	Differentiate between male and female cockroach (2 points)	2		
	-000000-			

7H8TFNN	NLCS/09/163
SUMMATIVE ASSESSM	ENT – II (2015-16)
SOCIAL SCIENCE	Class – IX

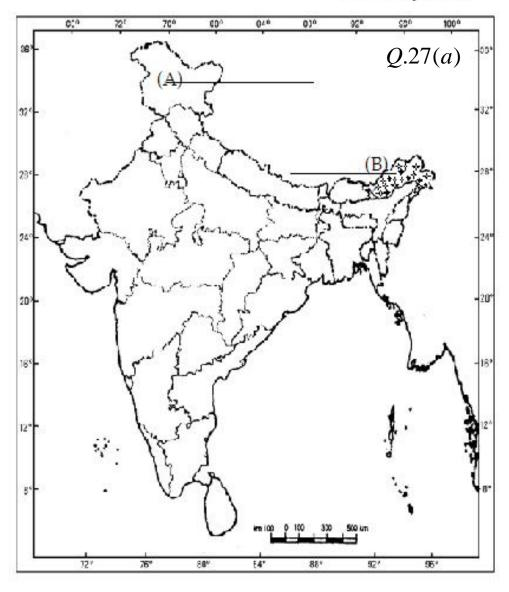
	Time allowed : 3 hours Maximum Marks : 90	
	<ul> <li>General Instructions :</li> <li>(i) The question paper has two sections (Section A and Section B) with 30 questions in all. All questions are compulsory.</li> <li>(ii) Marks are indicated against each question.</li> </ul>	
	(iii) Questions from serial number <b>1</b> to <b>8</b> are very short answer type questions. Each question carries <b>one mark</b> .	
	<ul> <li>(iv) Questions from serial number 9 to 20 are 3 marks questions. Answer of these questions should not exceed 80 words each.</li> <li>(v) Questions from serial number 21 to 26 are 5 marks questions. Answer of these</li> </ul>	
	<ul> <li>(v) Questions from schar hamber 21 to 20 are 5 marks questions. Answer of these questions should not exceed 120 words each.</li> <li>(vi) Question number 27 and 28 are map question of 3 marks each, from History and Geography respectively. After completion, attach the maps inside your answer book.</li> <li>(vii) Question number 29 and 30 are from Open Text themes and each question is of 5</li> </ul>	
	marks.	
	SECTION – A	
1.1	State how the pastoralist coped with failure of rainfall.	1
1.2	OR When and where was the Imperial Forest Research Institute set up in India?	1
	OR	
1.3	What was the impact of Enclosures on Midlands and the countries around in England ?	1
2	Why do the Monsoon winds change their direction? Give one reason.	1
3	What is an Election Manifesto?	1
4	On whose advice does the President of India exercise all his/her powers?	1
5	Mention any two groups/communities for whom reservation has been provided by the government.	1
6	Name a two economic categories of people who are vulnerable to poverty.	1
7	Give the full form of NFWP.	1
8	Why is the higher amount for urban areas has been fixed for poverty line despite of less calorie requirement ?	1
9.1	Evaluate how shifting cultivation helps the nomads in taking care of the soil and the environment.	3
0.0	OR	0
9.2	How were 'Forest laws' enacted in Java? Explain. OR	3
9.3	How did the English countryside change in the late 18th and early 19th century	3
	? Highlight any three changes.	
10.1	How did the British try to restrict the game of cricket to themselves only?	3
10.2	How is the history of clothing linked to the larger history of society?	3
11.1	How was the social superiority of amateurs seen in the composition of the cricket team in England ? Cite an exception to this practice.	3
	OR	_
11.2	Why did women wear corsets? Give reasons.	3
12	Which forest is found in the arid and semi arid regions of Gujarat, Rajasthan and neighbouring areas. Name the flora and fauna of this region.	3
13	Explain any three factors primarily responsible for uneven distribution of population in India.	3

birds which come to this region.         15       Are you in favour of Universal adult franchise ? Support your answer with arguments.         16       Why is a minister more powerful than a civil servant?         17       No person can be deprived of his life and personal liberty, except according t procedure established by law. Analyse the statement.         18       Give a brief account of poverty trends in India since 1973.         19       By whom and how is poverty trends in India since 1973.         20       "Poverty reduction is expected to mark better progress in the next ten to fifteen years Justify the statement.         21.1       Name the cattle reared by the Gujjar Bakkarwalas of Jammu and Kashmi Describe the reasons for their movement between high mountain and the valle of Kashmir.         OR         21.2         The spread of railways from the 1850s created which new demands on the Indian fores and how were they met with ? Explain.         OR         21.3         Why is it important to study the history of sports ? Give any five reasons.         OR         22.2         Describe the onset of monsoon in Indian context.         2         2         2         Describe the statement and summarize the important characteristics of rights.		
<ul> <li>Are you in favour of Universal adult franchise ? Support your answer with arguments.</li> <li>Why is a minister more powerful than a civil servant?</li> <li>No person can be deprived of his life and personal liberty, except according to procedure established by law. Analyse the statement.</li> <li>By whom and how is poverty line estimated in India ?</li> <li>"Poverty reduction is expected to mark better progress in the next ten to fifteen years Justify the statement.</li> <li>Name the cattle reared by the Gujjar Bakkarwalas of Jammu and Kashmi Describe the reasons for their movement between high mountain and the valle of Kashmir.</li> <li>OR</li> <li>The spread of railways from the 1850s created which new demands on the Indian fores and how were they met with ? Explain.</li> <li>What were the effects of the agricultural depression on land owners and agriculturworkers in England in 1930 s.</li> <li>Why is it important to study the history of sports ? Give any five reasons.</li> <li>Describe how did shoes too often cause conflicts during the nineteenth century in India 2</li> <li>Describe how did shoes too often cause conflicts during the nineteenth century in India 2</li> <li>Describe how and is should be such that can be made available to the others also Explain the statement and summarize the important characteristics or rights.</li> <li>"Lok Sabha is more powerful than Rajya Sabha." Prove with relevant examples?</li> <li>The student has to attempt any one map question from question numbers 27a, 27b am 27c. Question no. 28 is compulsory. The maps are attached with the question paper.</li> <li>(A) State related to the great herder community Gujjar Bakarwala.</li> <li>(B) State related to the great herder community Gujjar Bakarwala.</li> <li>(C) Areas of Bhotias herders in Uttrakhand</li> <li>OR</li> <li>(C) Areas of Bhotias herders in Uttrakhand</li> <li>(C) Areas of Bhotias herders in Uttrakhand</li> <li>(C) Areas</li></ul>	ry 3	(hy do migratory birds fly to Rann of Kachchh? Name any two types of migratory 3 rds which come to this region.
<ul> <li>16 Why is a minister more powerful than a civil servant?</li> <li>17 No person can be deprived of his life and personal liberty, except according to procedure established by Jaw. Analyse the statement.</li> <li>18 Give a brief account of poverty trends in India since 1973.</li> <li>19 By whom and how is poverty line estimated in India?</li> <li>20 "Poverty reduction is expected to mark better progress in the next ten to fifteen years Justify the statement.</li> <li>21.1 Name the cattle reared by the Gujjar Bakkarwalas of Jammu and Kashmi Describe the reasons for their movement between high mountain and the valle of Kashmir. OR</li> <li>21.2 The spread of railways from the 1850s created which new demands on the Indian fores and how were they met with? Explain.</li> <li>21.3 What were the effects of the agricultural depression on land owners and agricultur workers in England in 1930 s.</li> <li>22.1 Why is it important to study the history of sports? Give any five reasons. OR</li> <li>22.2 Describe how did shoes too often cause conflicts during the nineteenth century in India?</li> <li>23 Describe the onset of monsoon in Indian context.</li> <li>24 Describe the anti features of the Mangrove forests.</li> <li>25 The totams of the citizens should be such that can be made available to the others also Explain the statement and summarize the important characteristics of rights.</li> <li>26 "Lok Sabha is more powerful than Rajya Sabha." Prove with relevant examples? The student has to attempt any one map question from question numbers 27a, 27b and 27c. Question no. 28 is compulsory. The maps are attached with the question paper.</li> <li>27a Two items A and B are shown in the given political outline map of India. Identify the items with the help of following information and write their correct names on the line marked on the map.</li> <li>(A) State related to the great herder community Gujjar Bakarwala.</li> <li>(B) State to which Monpas belonged.</li> <li>(C) Areas of Bhotias herders in Uttrakhand</li> <li>(C</li></ul>	3	5
<ul> <li>No person can be deprived of his life and personal liberty, except according t procedure established by law. Analyse the statement.</li> <li>Give a brief account of poverty trends in India since 1973.</li> <li>By whom and how is poverty line estimated in India ?</li> <li>"Poverty reduction is expected to mark better progress in the next ten to fifteen years Justify the statement.</li> <li>Name the cattle reared by the Gujjar Bakkarwalas of Jammu and Kashmi Describe the reasons for their movement between high mountain and the valle of Kashmir.</li> <li>OR</li> <li>The spread of railways from the 1850s created which new demands on the Indian fores and how were they met with ? Explain.</li> <li>What were the effects of the agricultural depression on land owners and agriculturat workers in England in 1930 s.</li> <li>Why is it important to study the history of sports ? Give any five reasons.</li> <li>OR</li> <li>Describe how did shoes too often cause conflicts during the nineteenth century in India 102 Describe the onset of monsoon in Indian context.</li> <li>Describe the statement and summarize the important characteristics of rights.</li> <li>"Lok Sabha is more powerful than Rajya Sabha." Prove with relevant examples?</li> <li>The student has to attempt any one map question from question numbers 27a, 27b and 27c. Question no. 28 is compulsory. The maps are attached with the question paper.</li> <li>Xa ter elated to the great herder community Gujjar Bakarwala.</li> <li>(B) State related to the great herder community Gujjar Bakarwala.</li> <li>(C) Areas of Bhotias herders in Uttrakhand</li> <li>OR</li> <li>Cousting and the dip of following information and write their correct names on the line marked on the map.</li> <li>(A) State related to Oraon.</li> <li>(B) State related to Oraon.</li> <li>(B) State related to Uraon.</li> <li>(B) State related to Oraon.</li> <li>(C) Areas of Bhotias herders in Uttrakhand</li></ul>		
<ul> <li>Give a brief account of poverty trends in India since 1973.</li> <li>By whom and how is poverty line estimated in India ?</li> <li>"Poverty reduction is expected to mark better progress in the next ten to fifteen years Justify the statement.</li> <li>Name the cattle reared by the Gujjar Bakkarwalas of Jammu and Kashmi Describe the reasons for their movement between high mountain and the valle of Kashmir.</li> <li>OR</li> <li>The spread of railways from the 1850s created which new demands on the Indian fores and how were they met with ? Explain.</li> <li>OR</li> <li>What were the effects of the agricultural depression on land owners and agricultura workers in England in 1930 s.</li> <li>Why is it important to study the history of sports ? Give any five reasons.</li> <li>OR</li> <li>Describe how did shoes too often cause conflicts during the nineteenth century in India 2</li> <li>Describe the main features of the Mangrove forests.</li> <li>The claims of the citizens should be such that can be made available to the others also Explain the statement and summarize the important characteristics of rights.</li> <li>"Lok Sabha is more powerful than Rajya Sabha." Prove with relevant examples?</li> <li>The student has to attempt any one map question from question numbers 27a, 27b and 27c. Question no. 28 is compulsory. The maps are attached with the question paper.</li> <li>(A) State related to the great herder community Gujjar Bakarwala.</li> <li>(B) State to which Monpas belonged.</li> <li>On the same political outline map of India. Identify the items with the help of following information and write their correct names on the line marked on the map.</li> <li>(A) State related to Oraon.</li> <li>(B) State related to Oraon.</li> <li>(C) Areas of Bhotias herders in Uttrakhand</li> <li>OR</li> <li>(C) Areas of India known as tribal conflict.</li> <li>OR</li> <li>(C) Area of India known as tribal conflict.</li> <li>OR</li> <li>(a) Two items A and B are shown in the given political outline map of India. Identify the</li></ul>	to 3	o person can be deprived of his life and personal liberty, except according to 3
<ul> <li>By whom and how is poverty line estimated in India ?</li> <li>"Poverty reduction is expected to mark better progress in the next ten to fifteen years Justify the statement.</li> <li>21.1 Name the cattle reared by the Gujjar Bakkarwalas of Jammu and Kashmi Describe the reasons for their movement between high mountain and the valle of Kashmir.</li> <li>OR</li> <li>The spread of railways from the 1850s created which new demands on the Indian fores and how were they met with ? Explain.</li> <li>OR</li> <li>21.3 What were the effects of the agricultural depression on land owners and agricultural workers in England in 1930 s.</li> <li>22.1 Why is it important to study the history of sports ? Give any five reasons.</li> <li>OR</li> <li>22.2 Describe how did shoes too often cause conflicts during the nineteenth century in India 2</li> <li>Describe the onset of monsoon in Indian context.</li> <li>24 Describe the main features of the Mangrove forests.</li> <li>25 The claims of the citizens should be such that can be made available to the others also Explain the statement and summarize the important characteristics of rights.</li> <li>26 "Lok Sabha is more powerful than Rajya Sabha." Prove with relevant examples?</li> <li>The student has to attempt any one map question from question numbers 27a, 27b am 27c. August the help of following information and write their correct names on the line marked on the map.</li> <li>(A) State related to the great herder community Gujjar Bakarwala.</li> <li>(B) State to which Monpas belonged.</li> <li>On the same political outline map of India. Identify thes items with the help of following information and write their correct names on the line marked on the map.</li> <li>(A) State related to the great herder community Gujjar Bakarwala.</li> <li>(B) State to which Monpas belonged.</li> <li>On the same political outline map of India. Identify thes items with the help of following information and write their correct names on the line marked on the map.</li> <li>(A) State related to O</li></ul>	3	
<ul> <li>20 "Poverty reduction is expected to mark better progress in the next ten to fifteen years Justify the statement.</li> <li>21.1 Name the cattle reared by the Gujjar Bakkarwalas of Jammu and Kashmi Describe the reasons for their movement between high mountain and the valle of Kashmir.</li> <li>21.2 The spread of railways from the 1850s created which new demands on the Indian fores and how were they met with? Explain.</li> <li>21.3 What were the effects of the agricultural depression on land owners and agriculturation workers in England in 1930 s.</li> <li>22.1 Why is it important to study the history of sports? Give any five reasons. OR</li> <li>22.2 Describe how did shoes too often cause conflicts during the nineteenth century in India 2</li> <li>23.2 Describe the onset of monsoon in Indian context.</li> <li>24 Describe the main features of the Mangrove forests.</li> <li>25 The claims of the citizens should be such that can be made available to the others also Explain the statement and summarize the important characteristics of rights.</li> <li>26 "Lok Sabha is more powerful than Rajya Sabha." Prove with relevant examples? The student has to attempt any one map question from question numbers 27a, 27b and 27c. Question no. 28 is compulsory. The maps are attached with the question paper.</li> <li>27a Two items A and B are shown in the given political outline map of India. Identify the items with the help of following information and write their correct names on the line marked on the map.</li> <li>(A) State related to the great herder community Gujjar Bakarwala.</li> <li>(B) State to which Monpas belonged.</li> <li>(C) Areas of Bhotias herders in Uttrakhand OR</li> <li>(C) Areas of Bhotias herders in Uttrakhand OR</li> <li>(C) Areas of Bhotias herders in Uttrakhand OR</li> <li>(A) State related to Oraon.</li> <li>(B) State related to Oraon.</li> <li>(C) Area of India known as tribal conflict.</li> <li>(A) State related to Oraon.</li> <li>(B) State related to Areas of India, locate and label the following</li></ul>		
Describe the reasons for their movement between high mountain and the valle of Kashmir.         OR         21.2       The spread of railways from the 1850s created which new demands on the Indian fores and how were they met with? Explain.         OR         21.3       What were the effects of the agricultural depression on land owners and agricultural workers in England in 1930 s.         22.1       Why is it important to study the history of sports? Give any five reasons.         OR       OR         22.2       Describe how did shoes too often cause conflicts during the nineteenth century in India 1         23       Describe the onset of monsoon in Indian context.         24       Describe the main features of the Mangrove forests.         25       The claims of the citizens should be such that can be made available to the others also Explain the statement and summarize the important characteristics of rights.         26       "Lok Sabha is more powerful than Rajya Sabha." Prove with relevant examples?         The student has to attempt any one map question from question numbers 27a, 27b and 27c. Question no. 28 is compulsory. The maps are attached with the question paper.         27a       Two items A and B are shown in the given political outline map of India. Identify thest items with the help of following information and write their correct names on the line marked on the map.         (A)       State related to Oraon.       (B) State related to Alluri Sitaram Raju.         (C)	s". 3	overty reduction is expected to mark better progress in the next ten to fifteen years". 3
<ul> <li>21.2 The spread of railways from the 1850s created which new demands on the Indian fores and how were they met with ? Explain.</li> <li>OR</li> <li>21.3 What were the effects of the agricultural depression on land owners and agriculturat workers in England in 1930 s.</li> <li>22.1 Why is it important to study the history of sports ? Give any five reasons.</li> <li>OR</li> <li>22.2 Describe how did shoes too often cause conflicts during the nineteenth century in India 2</li> <li>24 Describe the onset of monsoon in Indian context.</li> <li>25 The claims of the citizens should be such that can be made available to the others also Explain the statement and summarize the important characteristics of rights.</li> <li>26 "Lok Sabha is more powerful than Rajya Sabha." Prove with relevant examples?</li> <li>The student has to attempt any one map question from question numbers 27a, 27b and 27c. Question no. 28 is compulsory. The maps are attached with the question paper.</li> <li>27a Two items A and B are shown in the given political outline map of India. Identify these items with the help of following information and write their correct names on the line marked on the map.</li> <li>(A) State related to the great herder community Gujjar Bakarwala.</li> <li>(B) State to which Monpas belonged.</li> <li>On the same political outline map of India, locate and label the following item wit appropriate symbol.</li> <li>(C) Areas of Bhotias herders in Uttrakhand</li> <li>(C) Areas of Bhotias herders in Uttrakhand</li> <li>(A) State related to Oraon.</li> <li>(B) State related to Oraon.</li> <li>(C) Area of India Noraon.</li> <li>(D) State related to Oraon.</li> <li>(D) State related to Oraon.</li> <li>(D) State related to Alluri Sitaram Raju.</li> <li>(D) the same political outline map of India, locate and label the following item wit appropriate symbol.</li> <li>(C) Area of India known as tribal conflict.</li> <li>OR</li> <li>27c (a) Two items A and B are shown in the given political outline map of India. Identified app</li></ul>		escribe the reasons for their movement between high mountain and the valley
OR         OR         21.3       What were the effects of the agricultural depression on land owners and agricultural workers in England in 1930 s.         22.1       Why is it important to study the history of sports ? Give any five reasons.         OR         22.1       Why is it important to study the history of sports ? Give any five reasons.         OR         22.2       Describe how did shoes too often cause conflicts during the nineteenth century in India 1         23       Describe the onset of monsoon in Indian context.         24       Describe the main features of the Mangrove forests.         25       The claims of the citizens should be such that can be made available to the others also Explain the statement and summarize the important characteristics of rights.         26       "Lok Sabha is more powerful than Rajya Sabha." Prove with relevant examples?         The student has to attempt any one map question from question numbers 27a, 27b and 27c. Question no. 28 is compulsory. The maps are attached with the question paper.         27a       Two items A and B are shown in the given political outline map of India. Identify these items with the help of following information and write their correct names on the line marked on the map.         (A)       State related to the great herder community Gujjar Bakarwala.         (B)       State rolates herders in Uttrakhand <b>OR OR</b> 27b		OR
<ul> <li>21.3 What were the effects of the agricultural depression on land owners and agricultural workers in England in 1930 s.</li> <li>22.1 Why is it important to study the history of sports ? Give any five reasons. OR</li> <li>22.2 Describe how did shoes too often cause conflicts during the nineteenth century in India 2</li> <li>23 Describe the onset of monsoon in Indian context.</li> <li>24 Describe the main features of the Mangrove forests.</li> <li>25 'The claims of the citizens should be such that can be made available to the others also Explain the statement and summarize the important characteristics of rights.</li> <li>26 "Lok Sabha is more powerful than Rajya Sabha." Prove with relevant examples? The student has to attempt any one map question from question numbers 27a, 27b and 27c. Question no. 28 is compulsory. The maps are attached with the questing paper.</li> <li>27a Two items A and B are shown in the given political outline map of India. Identify these items with the help of following information and write their correct names on the line marked on the map.</li> <li>(A) State related to the great herder community Gujjar Bakarwala.</li> <li>(B) State to which Monpas belonged.</li> <li>On the same political outline map of India, Identify these items with the help of following information and write their correct names on the line marked on the map.</li> <li>(C) Areas of Bhotias herders in Uttrakhand</li> <li>OR</li> <li>27b Two items A and B are shown in the given political outline map of India. Identify these items with the help of following information and write their correct names on the line marked on the map.</li> <li>(A) State related to Oraon.</li> <li>(B) State related to Oraon.</li> <li>(C) Area of Bhotias herders in Uttrakhand</li> <li>OR</li> <li>(A) State related to Oraon.</li> <li>(B) State related to Alluri Sitaram Raju.</li> <li>On the same political outline map of India, locate and label the following item with appropriate symbol.</li> <li>(C) Area of India known as tribal conflict</li></ul>	sts 5	ne spread of railways from the 1850s created which new demands on the Indian forests 5 and how were they met with? Explain.
<ul> <li>workers in England in 1930 s.</li> <li>22.1 Why is it important to study the history of sports ? Give any five reasons.</li> <li>OR</li> <li>22.2 Describe how did shoes too often cause conflicts during the nineteenth century in India ?</li> <li>23 Describe the onset of monsoon in Indian context.</li> <li>24 Describe the main features of the Mangrove forests.</li> <li>25 'The claims of the citizens should be such that can be made available to the others also Explain the statement and summarize the important characteristics of rights.</li> <li>26 "Lok Sabha is more powerful than Rajya Sabha." Prove with relevant examples?</li> <li>27. Cuestion no. 28 is compulsory. The maps are attached with the question paper.</li> <li>27a Two items A and B are shown in the given political outline map of India. Identify thes items with the help of following information and write their correct names on the line marked on the map.</li> <li>(A) State related to the great herder community Gujjar Bakarwala.</li> <li>(B) State to which Monpas belonged.</li> <li>On the same political outline map of India. Identify thes items with the help of following information and write their correct names on the line marked on the map.</li> <li>(C) Areas of Bhotias herders in Uttrakhand</li> <li>OR</li> <li>27b Two items A and B are shown in the given political outline map of India. Identify thes items with the help of following information and write their correct names on the line marked on the map.</li> <li>(A) State related to Oraon.</li> <li>(B) State related to Oraon.</li> <li>(C) Area of Bhotias herders in Uttrakhand</li> <li>OR</li> <li>(C) Area of India known as tribal conflict.</li> <li>OR</li> <li>27c (a) Two items A and B are shown in the given political outline map of India. Identify the same political outline map of India, locate and label the following item with appropriate symbol.</li> <li>(C) Area of India known as tribal conflict.</li> </ul>		
OR         22.2       Describe how did shoes too often cause conflicts during the nineteenth century in India 1         23       Describe the onset of monsoon in Indian context.         24       Describe the main features of the Mangrove forests.         25       'The claims of the citizens should be such that can be made available to the others also Explain the statement and summarize the important characteristics of rights.         26       "Lok Sabha is more powerful than Rajya Sabha." Prove with relevant examples?         The student has to attempt any one map question from question numbers 27a, 27b and 27c. Question no. 28 is compulsory. The maps are attached with the question paper.         27a       Two items A and B are shown in the given political outline map of India. Identify these items with the help of following information and write their correct names on the line marked on the map.         (A)       State related to the great herder community Gujjar Bakarwala.         (B)       State to which Monpas belonged.         On the same political outline map of India, locate and label the following item wit appropriate symbol.         (C)       Areas of Bhotias herders in Uttrakhand         OR         OR         OR         OR         OR         OR         OR         OR         O	al 5°	What were the effects of the agricultural depression on land owners and agricultural5workers in England in 1930 s.
<ul> <li>23 Describe the onset of monsoon in Indian context.</li> <li>24 Describe the main features of the Mangrove forests.</li> <li>25 'The claims of the citizens should be such that can be made available to the others also Explain the statement and summarize the important characteristics of rights.</li> <li>26 "Lok Sabha is more powerful than Rajya Sabha." Prove with relevant examples?</li> <li>27 The student has to attempt any one map question from question numbers 27a, 27b and 27c. Question no. 28 is compulsory. The maps are attached with the question paper.</li> <li>27a Two items A and B are shown in the given political outline map of India. Identify thes items with the help of following information and write their correct names on the line marked on the map.</li> <li>(A) State related to the great herder community Gujjar Bakarwala.</li> <li>(B) State to which Monpas belonged.</li> <li>On the same political outline map of India, locate and label the following item wit appropriate symbol.</li> <li>(C) Areas of Bhotias herders in Uttrakhand</li> <li>OR</li> <li>27b Two items A and B are shown in the given political outline map of India. Identify thes items with the help of following information and write their correct names on the line marked on the map.</li> <li>(A) State related to Oraon.</li> <li>(B) State related to Oraon.</li> <li>(C) Area of India outline map of India, locate and label the following item wit appropriate symbol.</li> <li>(C) Area of India theorem of India, locate and label the following item wit appropriate symbol.</li> <li>(C) Area of India known as tribal conflict.</li> <li>OR</li> <li>27c (a) Two items A and B are shown in the given political outline map of India. Identify the sitems with the help of following information and write their correct names on the line marked on the map.</li> </ul>	5	
<ul> <li>24 Describe the main features of the Mangrove forests.</li> <li>25 'The claims of the citizens should be such that can be made available to the others also Explain the statement and summarize the important characteristics of rights.</li> <li>26 "Lok Sabha is more powerful than Rajya Sabha." Prove with relevant examples? The student has to attempt any one map question from question numbers 27a, 27b and 27c. Cuestion no. 28 is compulsory. The maps are attached with the question paper.</li> <li>27a Two items A and B are shown in the given political outline map of India. Identify these items with the help of following information and write their correct names on the line marked on the map.</li> <li>(A) State related to the great herder community Gujjar Bakarwala.</li> <li>(B) State to which Monpas belonged. On the same political outline map of India, locate and label the following item with appropriate symbol.</li> <li>(C) Areas of Bhotias herders in Uttrakhand</li> <li>OR</li> <li>27b Two items A and B are shown in the given political outline map of India. Identify these items with the help of following information and write their correct names on the line marked on the map.</li> <li>(A) State related to Oraon.</li> <li>(B) State related to Oraon.</li> <li>(C) Area of India outline map of India, locate and label the following item with appropriate symbol.</li> <li>(C) Area of India information and write their correct names on the line marked on the map.</li> <li>(A) State related to Oraon.</li> <li>(B) State related to Alluri Sitaram Raju.</li> <li>(C) Area of India known as tribal conflict.</li> <li>OR</li> <li>27c (a) Two items A and B are shown in the given political outline map of India. Identify</li> </ul>	? 5	escribe how did shoes too often cause conflicts during the nineteenth century in India? 5
<ul> <li>25 The claims of the citizens should be such that can be made available to the others also Explain the statement and summarize the important characteristics of rights.</li> <li>26 "Lok Sabha is more powerful than Rajya Sabha." Prove with relevant examples? The student has to attempt any one map question from question numbers 27a, 27b and 27c. Question no. 28 is compulsory. The maps are attached with the question paper.</li> <li>27a Two items A and B are shown in the given political outline map of India. Identify these items with the help of following information and write their correct names on the line marked on the map.</li> <li>(A) State related to the great herder community Gujjar Bakarwala.</li> <li>(B) State to which Monpas belonged. On the same political outline map of India, locate and label the following item wit appropriate symbol.</li> <li>(C) Areas of Bhotias herders in Uttrakhand</li> <li>27b Two items A and B are shown in the given political outline map of India. Identify these items with the help of following information and write their correct names on the line marked on the map.</li> <li>(A) State related to Oraon.</li> <li>(B) State related to Oraon.</li> <li>(C) Area of India outline map of India, locate and label the following item wit appropriate symbol.</li> <li>(C) Area of India outline map of India, locate and label the following item wit appropriate symbol.</li> <li>(C) Area of India known as tribal conflict.</li> <li>OR</li> <li>27c (a) Two items A and B are shown in the given political outline map of India. Identify the state political outline map of India, locate and label the following item wit appropriate symbol.</li> </ul>	5	escribe the onset of monsoon in Indian context. 5
Explain the statement and summarize the important characteristics of rights.         26       "Lok Sabha is more powerful than Rajya Sabha." Prove with relevant examples?         The student has to attempt any one map question from question numbers 27a, 27b and 27c. Question no. 28 is compulsory. The maps are attached with the question paper.         27a       Two items A and B are shown in the given political outline map of India. Identify these items with the help of following information and write their correct names on the line marked on the map.         (A)       State related to the great herder community Gujjar Bakarwala.         (B)       State rowthich Monpas belonged.         On the same political outline map of India, locate and label the following item with appropriate symbol.         (C)       Areas of Bhotias herders in Uttrakhand         OR       27b         Two items A and B are shown in the given political outline map of India. Identify these items with the help of following information and write their correct names on the line marked on the map.         (A)       State related to Oraon.         (B)       State related to Oraon.         (B)       State related to Oraon.         (B)       State related to Oraon.         (C)       Area of India known as tribal conflict.         (A)       State related to Oraon.         (B)       State related to Oraon.         (C)       Area of India known as tribal conflict.	5	escribe the main features of the Mangrove forests. 5
The student has to attempt any one map question from question numbers 27a, 27b and 27c. Question no. 28 is compulsory. The maps are attached with the question paper.         27a       Two items A and B are shown in the given political outline map of India. Identify these items with the help of following information and write their correct names on the line marked on the map.         (A)       State related to the great herder community Gujjar Bakarwala.         (B)       State to which Monpas belonged.         On the same political outline map of India, locate and label the following item wit appropriate symbol.         (C)       Areas of Bhotias herders in Uttrakhand         OR         27b       Two items A and B are shown in the given political outline map of India. Identify these items with the help of following information and write their correct names on the line marked on the map.         (A)       State related to Oraon.         (B)       State related to Oraon.         (B)       State related to Oraon.         (C)       Area of India known as tribal conflict.         OR         27c       (a)         Two items A and B are shown in the given political outline map of India. Identify these items with the help of following information and write their correct names on the line marked on the map.         (A)       State related to Oraon.       (B)         (C)       Area of India known as tribal conflict.	o.' 5	
<ul> <li>27c. Question no. 28 is compulsory. The maps are attached with the question paper.</li> <li>27a Two items A and B are shown in the given political outline map of India. Identify these items with the help of following information and write their correct names on the line marked on the map. <ul> <li>(A) State related to the great herder community Gujjar Bakarwala.</li> <li>(B) State to which Monpas belonged.</li> <li>On the same political outline map of India, locate and label the following item with appropriate symbol.</li> <li>(C) Areas of Bhotias herders in Uttrakhand</li> </ul> </li> <li>27b Two items A and B are shown in the given political outline map of India. Identify these items with the help of following information and write their correct names on the line marked on the map. <ul> <li>(A) State related to Oraon.</li> <li>(B) State related to Oraon.</li> <li>(C) Area of India outline map of India, locate and label the following item with appropriate symbol.</li> <li>(C) Area of India outline map of India, locate and label the following item with appropriate symbol.</li> <li>(C) Area of India to Oraon.</li> <li>(B) State related to Alluri Sitaram Raju.</li> <li>On the same political outline map of India, locate and label the following item with appropriate symbol.</li> <li>(C) Area of India known as tribal conflict.</li> </ul> </li> <li>27c (a) Two items A and B are shown in the given political outline map of India. Identify the superopriate symbol.</li> </ul>	5	Lok Sabha is more powerful than Rajya Sabha." Prove with relevant examples? 5
<ul> <li>items with the help of following information and write their correct names on the line marked on the map.         <ul> <li>(A) State related to the great herder community Gujjar Bakarwala.</li> <li>(B) State to which Monpas belonged.</li> <li>On the same political outline map of India, locate and label the following item wit appropriate symbol.</li> <li>(C) Areas of Bhotias herders in Uttrakhand</li> </ul> </li> <li>27b Two items A and B are shown in the given political outline map of India. Identify these items with the help of following information and write their correct names on the line marked on the map.                 <ul> <li>(A) State related to Oraon.</li> <li>(B) State related to Oraon.</li></ul></li></ul>	d	
On the same political outline map of India, locate and label the following item with appropriate symbol.       (C) Areas of Bhotias herders in Uttrakhand         OR       0R         27b       Two items A and B are shown in the given political outline map of India. Identify these items with the help of following information and write their correct names on the line marked on the map.         (A)       State related to Oraon.       (B)       State related to Alluri Sitaram Raju.         On the same political outline map of India, locate and label the following item with appropriate symbol.       (C)       Area of India known as tribal conflict.         27c       (a)       Two items A and B are shown in the given political outline map of India. Identify		arked on the map. A) State related to the great herder community Gujjar Bakarwala.
OR         27b       Two items A and B are shown in the given political outline map of India. Identify these items with the help of following information and write their correct names on the line marked on the map.         (A)       State related to Oraon.       (B)       State related to Alluri Sitaram Raju.         On the same political outline map of India, locate and label the following item with appropriate symbol.       (C)       Area of India known as tribal conflict.         OR         27c       (a)       Two items A and B are shown in the given political outline map of India. Identify	th	n the same political outline map of India, locate and label the following item with oppropriate symbol.
<ul> <li>items with the help of following information and write their correct names on the line marked on the map.</li> <li>(A) State related to Oraon. (B) State related to Alluri Sitaram Raju.</li> <li>On the same political outline map of India, locate and label the following item with appropriate symbol.</li> <li>(C) Area of India known as tribal conflict.</li> </ul>		
On the same political outline map of India, locate and label the following item with appropriate symbol.       (C) Area of India known as tribal conflict.         Image: Constraint of the same political contraint of the		arked on the map.
27c (a) Two items A and B are shown in the given political outline map of India. Identif	th	n the same political outline map of India, locate and label the following item with poropriate symbol. () Area of India known as tribal conflict.
	<b>6</b> . 0	
names on the lines marked on the map. (A) The state where the British government had established a monopoly t	ect	these items with the help of the following information and write their correct names on the lines marked on the map.

	<ul> <li>trade in opium.</li> <li>(B) The state where opium was grown without British influence</li> <li>(b) On the same political outline map of India, locate and label the following item with appropriate symbol.</li> <li>(C) The state where the British forced to grow opium.</li> </ul>	
28	<ul> <li>(a) Two features (A) and (B) are shown in the political outline map of India. Identify these features with the help of the following information and write their correct names on the lines marked on the map.</li> <li>(A) A meteorological station.</li> <li>(B) A wildlife sanctuary.</li> <li>(b) On the same political outline map of India locate and label the following feature with appropriate symbol.</li> <li>(C) The most sparsely populated state.</li> </ul>	3
	SECTION - B (OTBA) (* Please ensure that open text of the given theme is supplied with this question paper)	
	Theme : Food Security in India	
29	Explain the changes that have taken place over the years in our Public distribution system. Suggest any two measures to make PDS system more efficient.	5
30	What are the various ways to curb the problem of food wastage? Explain any five.	5
	-000000-	

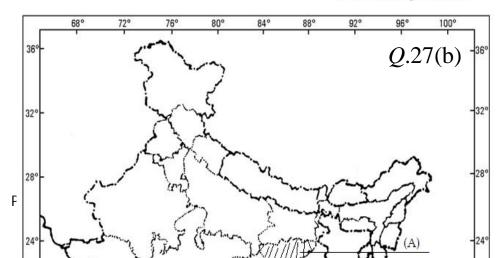
Roll No. \_\_\_\_\_

Political Map of India

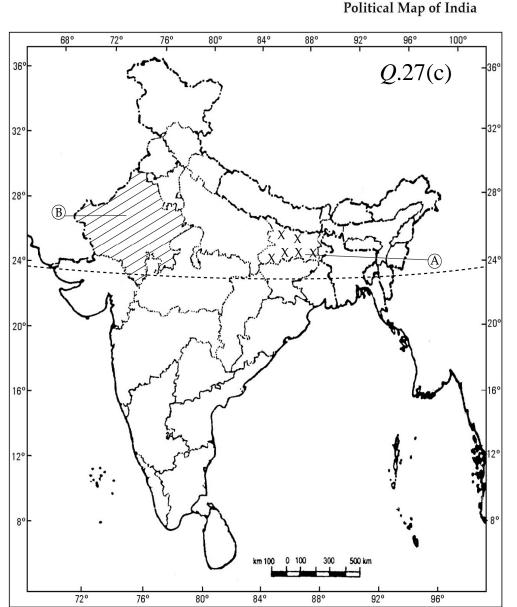


Roll No. \_\_\_\_\_

Political Map of India



Roll No. \_\_\_\_\_



84°

88°

Political Map of India

Roll No. \_\_\_\_\_

Political Map of India

